Third/Fourth Semester B.E. Degree Examination, July/August 2021

COMPUTER AIDED MACHINE DRAWING

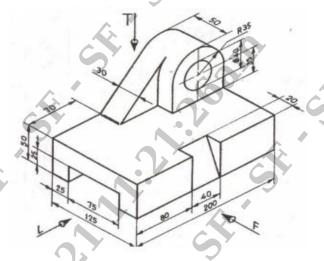
Time: 3 Hours Max. Marks: 100

Note: 1. Answer any ONE question from each of the parts A, B and C.

- 2. Use First angleprojections only.
- 3. If any data is missing it may be suitably assumed and mentioned.
- 4. All the calculations should be on the answer sheet supplied.
- 5. All the dimensions are in mm.
- 6. Drawing instruments may or may not be used for sketching.
- 7. Part C assembly view should be in 3-D and other views in 2-D.

Part - A

1. Using First Angle Projection, Draw the Orthographic Views of the object shown in fig below.



25 Marks

2. Draw the two views of square-headed bolt M25X100 and a thread length of 60mm, with a square nut indicates all the proportions and actual dimensions.

25 Marks

Part – B

- 3. Draw the following view of a SOCKET and SPIGOT COTTER JOINT used to joining two rods of diameter 20 mm (a) Sectional front view (b) A view looking from socket end. (25 Marks)
- 4.Draw sectional front view and side view of Oldhams's coupling to connect two rods of diameter 20 mm, indicate all dimensions. (25 Marks)

						100/102/100/100/100/100/100/100/100/100/
USN						18ME36A/18MEA306/18MA36/18ME46A

Part - C

- 5. Figure 1 shows the details of a "PLUMBER BLOCK". Assemble the parts of the show the following views.
 - a. Half sectional front view showing the right half in section.

b. Top view.

(50 Marks)

- 6. Figure 2 shows the part drawing of a "TAIL-STOCK". Assemble the Parts and show the following views.
 - a. Sectional front view

b. Top view.

(50 Marks)

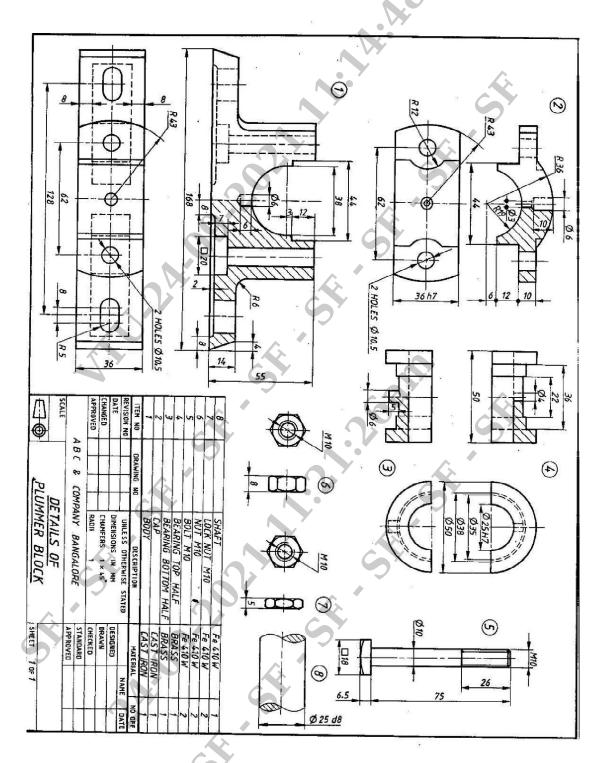


Figure 1: details of a "PLUMBER BLOCK"

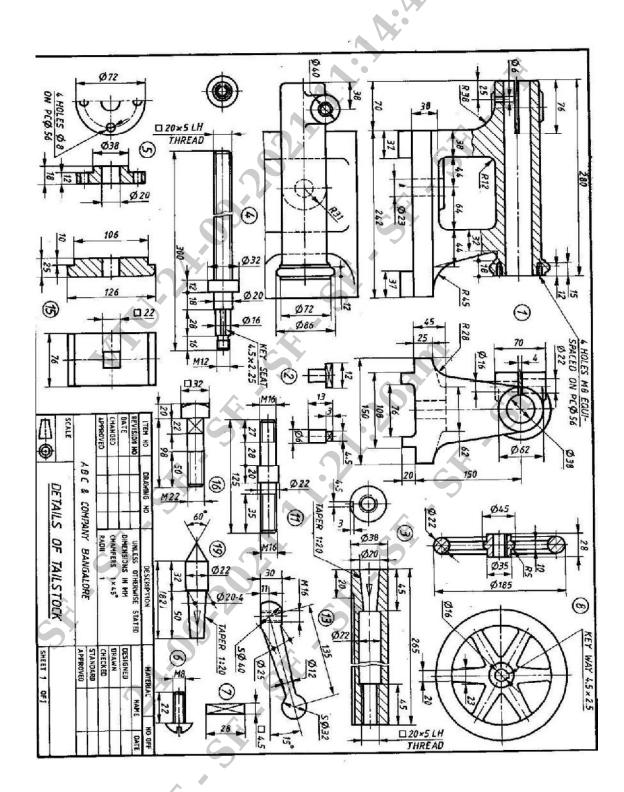


Figure 2 Details of a "TAIL-STOCK"

Page 4 of 4